Block Pounds

NAME _____

In each problem A through D, use the pictures to determine the weight of each block.

A

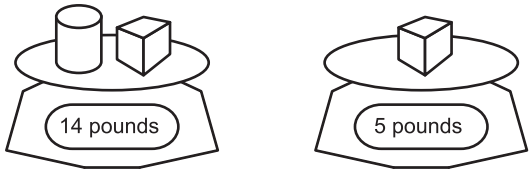

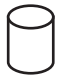 = _____ pounds

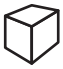 = _____ pounds

B

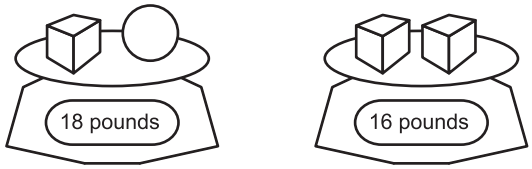

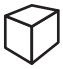 = _____ pounds

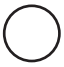 = _____ pounds

C

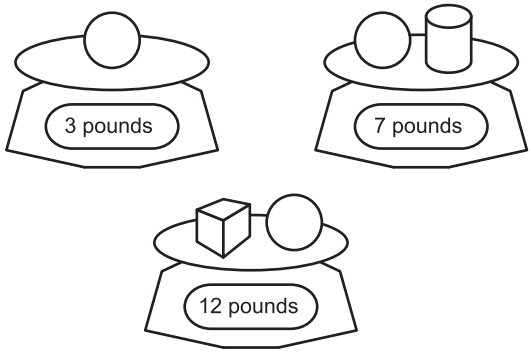

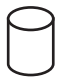 = _____ pounds

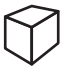 = _____ pounds

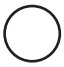 = _____ pounds

D

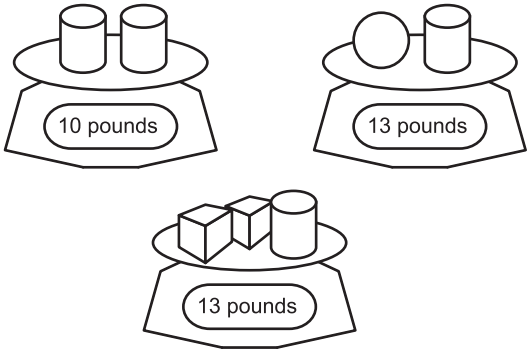

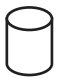 = _____ pounds

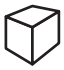 = _____ pounds

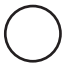 = _____ pounds

NCTM ILLUMINATIONS marcopolo

© 2009 National Council of Teachers of Mathematics
http://illuminations.nctm.org