



Sports Numbers

NAME _____

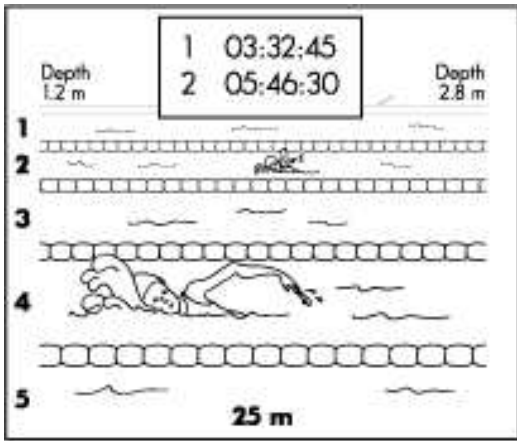
Use the four sports scenes to complete the following activities.



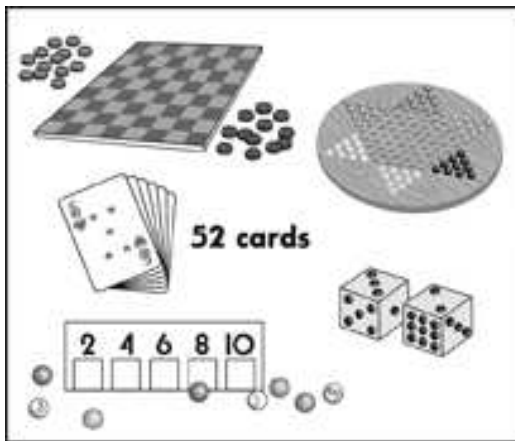
a.



b.



c.



d.

1. For each sports scene, write about the different ways numbers are used.

- a.
- b.
- c.
- d.

2. Pick one number (from one of the four pictures) and write a description of how that number is used.